PWO – Surveying and Cost Estimation

T026

Wednesday, 28/11/2018

08:30 – 11:30 AM

WORKFORCE DEVELOPMENT AUTHORITY

P.O. BOX 2707 Kigali, Rwanda Tel: (+250) 255113365

ADVANCED LEVEL NATIONAL EXAMINATIONS, 2018, TECHNICAL AND PROFESSIONAL STUDIES

EXAM TITLE: SURVEYING AND COST ESTIMATION

OPTION: Public Works (PWO)

DURATION: 3 hours

INSTRUCTIONS:

The paper is composed of **the following sections**:

Section I: Twelve (12) compulsory questions.	**55 marks**
Section II: Attempt **any three (3)** out of five questions.	**30 marks**
Section III: Attempt **any one (1)** out of three questions.	**15 marks**

Allowed materials:

- Calculator, Ruler and square

Note:

Every candidate is required to carefully comply with the above instructions. Penalty measures will be applied on their strict consideration.

Section I. Twelve (12) Compulsory questions — 55 marks

01. The first operation to be carried out when surveying starts on new site is a reconnaissance; enumerate six tasks which are done during this phase. **(6 marks)**

02. Differentiate three types of errors in surveying work. **(3 marks)**

03. In their method of construction and operation levels are categorized into three types list and explain them clearly. **(6 marks)**

04. Explain the height of the plane of collimation, HPC, and show how it is calculated. **(4 marks)**

05. Site surveys are carried out for many reasons, enumerate any six. **(6 marks)**

06. Detailed estimate is prepared in two stages. Clearly mention and explain them. **(4 marks)**

07. What are the steps needed for Estimating? **(3 marks)**

08. Explain four elements of principles of unit measurement in Estimating. **(8 marks)**

09. From the information provided in the table below, complete the table with the missing information: **(5 marks)**

S/N	Particulars of Items	Unit of measurement
1.	Lime concrete(L.C) in foundation	m^3
2.	Rock excavation	m^3
3	Grouting of cracks, joints	m^2
4	Supply of cement	bag
5	Fixing windows	number
6	Polishing of wood work	Pieces
7	Varnishing	liters
8	2.5 cm marble flooring over 7.5 cm L.C including L.C	m^2
9	Skirting	number
10	Cement concrete	m^3

Angular
linear

10. What is the difference between "An estimate" and "Actual Cost"? **(4 marks)**

11. Explain clearly the term" Levelling" **(3 marks)**

12. Calculate the area to be quoted of a rectangular plot of land of 195.142m length and 25.337 m width. **(3 marks)**

Section II. Choose and answer any three (3) questions 30 marks

13. Describe the different types of measurement. **(10 marks)**

14. Station 1+271.07 must be marked in the field. If the steel tape to be used is only 43.98 which is under standard condition and the temperature will be 55°C at the time of measurement. How far from the station mark 0+843.31 will the surveyor have to measure to locate the new station? **(10 marks)**

15. After listing a three (3) principal system used by method of volume measurement and defining cross section method, outline six (6) types of cross section commonly used in route survey. **(10 marks)**

16. Prepare an approximate estimate of building project with total plinth area of all building of 526m² and from the following data:

- Plinth area rate 60000 FRW per Sq.m
- Cost of water supply at 7.5% of cost of building.
- Cost of Sanitary and Electrical installations each at 15% of cost of building.
- Cost of architectural features at 3% of building cost.
- Cost of roads and lawns at 8% of building cost.
- Cost of P.S. and contingencies at 10% of building cost.

Determine the total cost of building with the supervision of 15% of the entire project. **(10 marks)**

17. The following width of road embankment is 44m. The side slopes are 2:1.The depths along the centre line road at the intervals of 20m are 2.15, 2.10, 2.01, 1.80, 2.0, 2.04, 2.12, 1.95m. Calculate the Quantity of earth work by:

a) Trapezoidal rule

b) Prismoidal rule. **(10 marks)**

Section III. Choose and answer any one (1) question — 15 marks

18. From the given figure below calculate the details estimate for the Compound Wall for the following considerations:

1) Brick pillars of size 230x 230 size are built every 3 meters
2) The expansion joints are provided for every 6m length

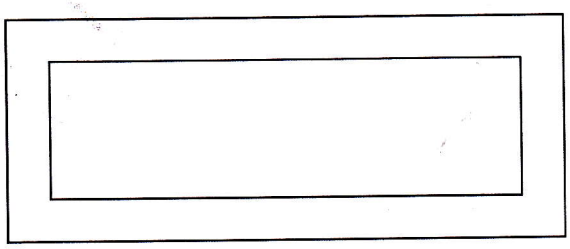

Plot: 15 X 12 (meters)

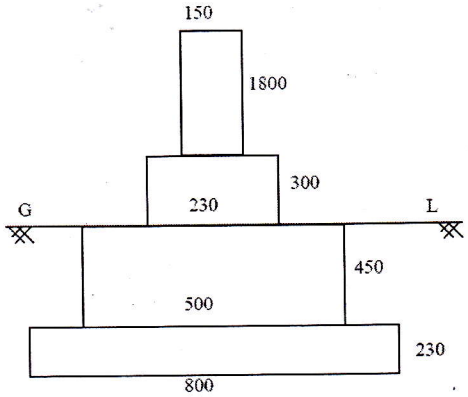

Cross-section of the compound wall (mm)

(15 marks)

19.

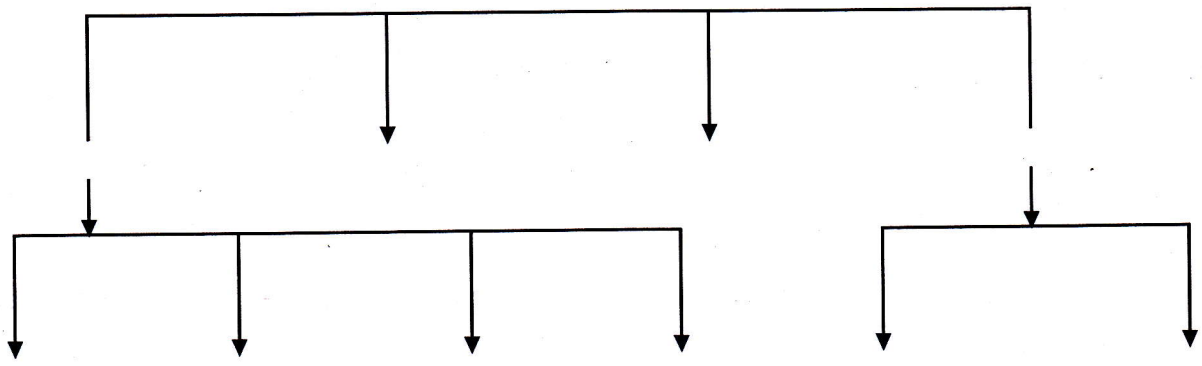

Consider the flow diagram below and fill in proper locations following expressions related to cost estimate: Actual cost of land, brochorage if any, cost of labor, cost of land, cost of materials, cost of structure, contingencies at 5%, cost of surveying, legal expenses, cost of verification and execution of deeds.

(15 marks)

20. Show with neat sketches the characteristic features for contour lines of the following:

(i) A pond (ii) A hill (iii) A saddle (iv) Vertical cliff and (v) Overhanging cliff.

(15 marks)